TRƯỜNG MẦM NON SƠN CA

BÀI TẬP TOÁN CHO TRẺ MGL (5-6 TUỔI)

Giáo viên thực hiện : Nguyễn Thị Ngọc Linh

Bài 1:

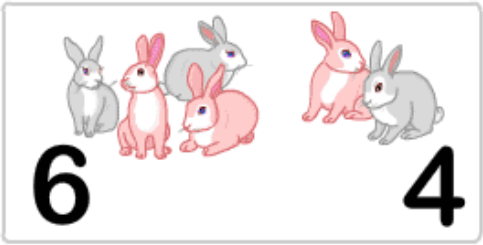

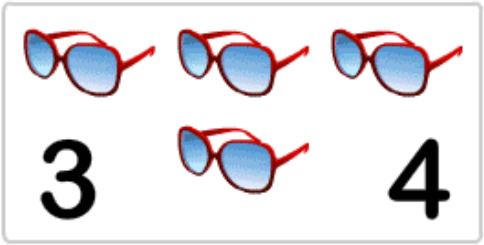

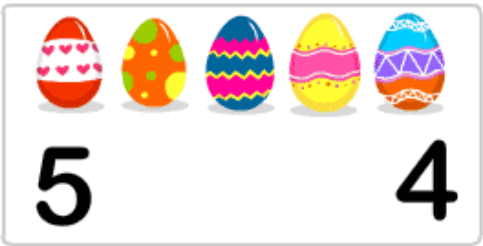

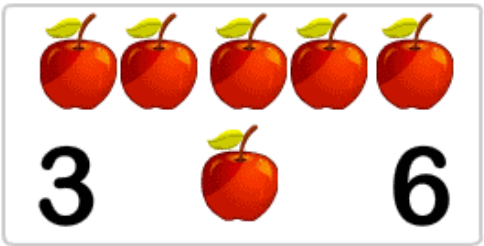

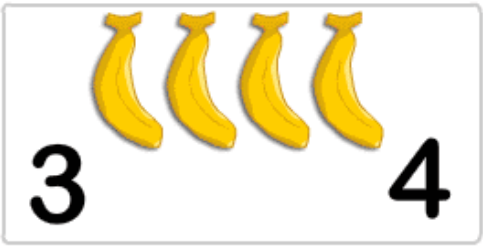

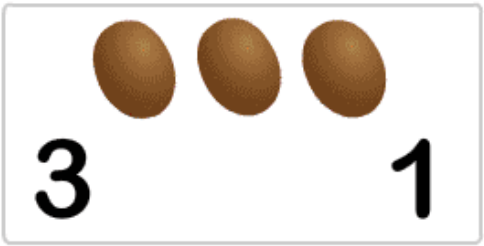

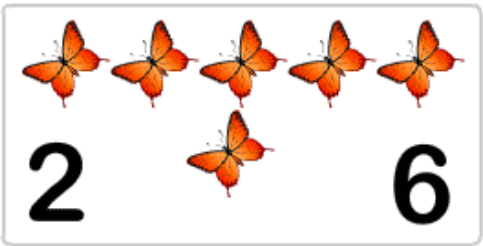

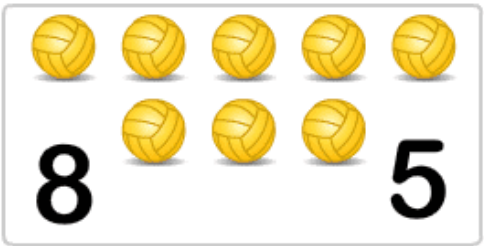

Bé hãy đếm hình và khoanh vào số thích hợp

Bài 2:

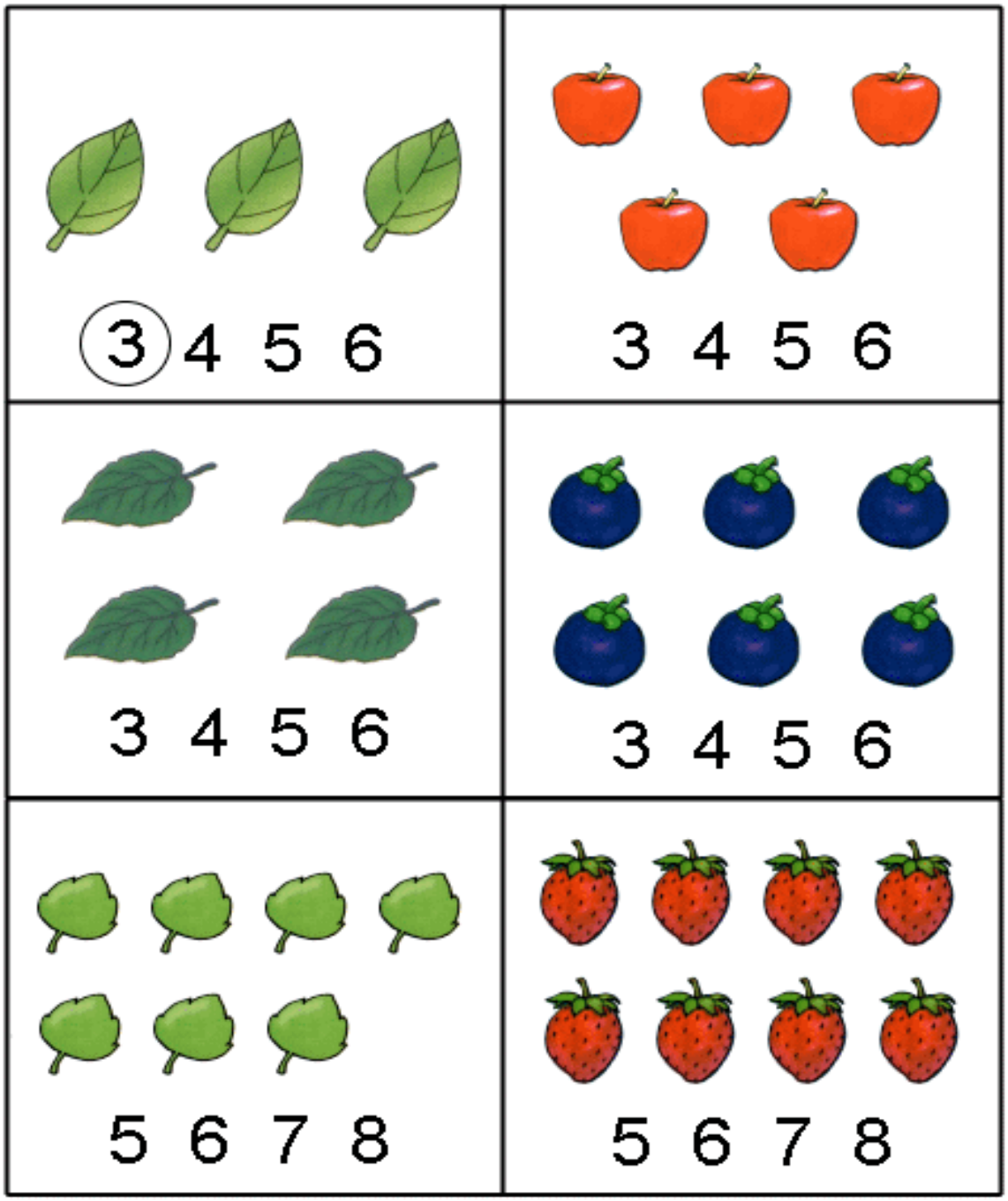

Bé hãy đếm hình và khoanh vào số thích hợp

Bài 3 : Bé hãy đếm và viết số thích hợp

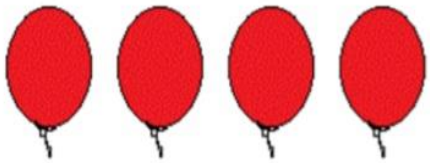	
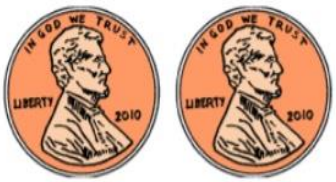	
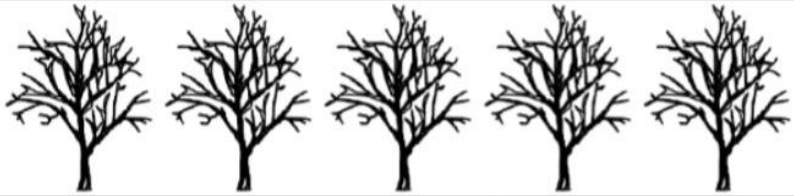	
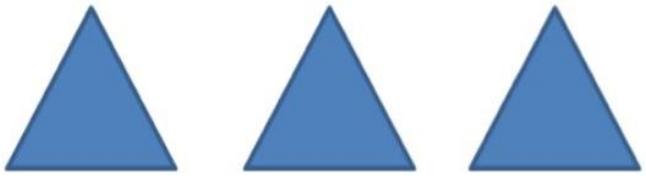	
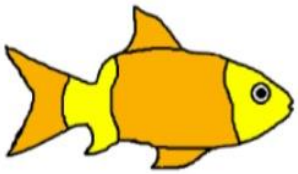	
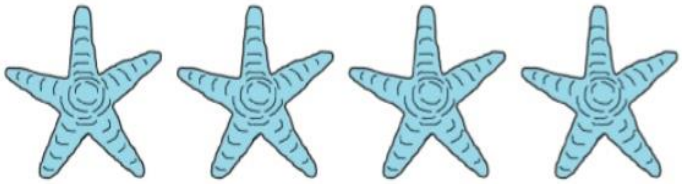	
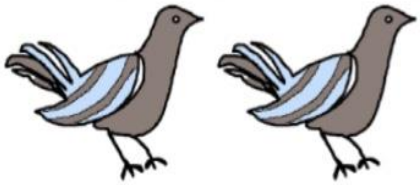	

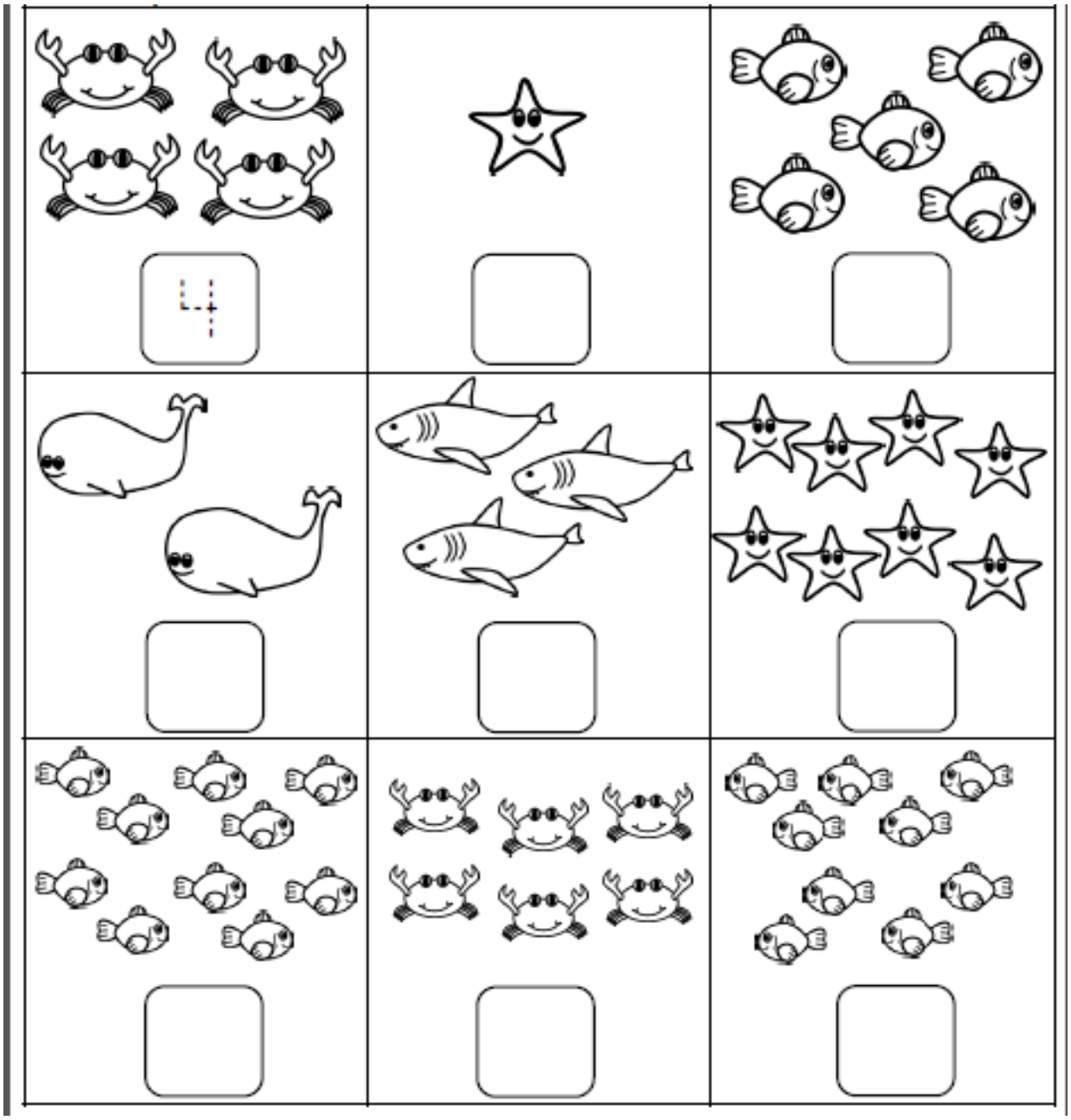

Bài 4 : Bé hãy đếm và nối với số thích hợp

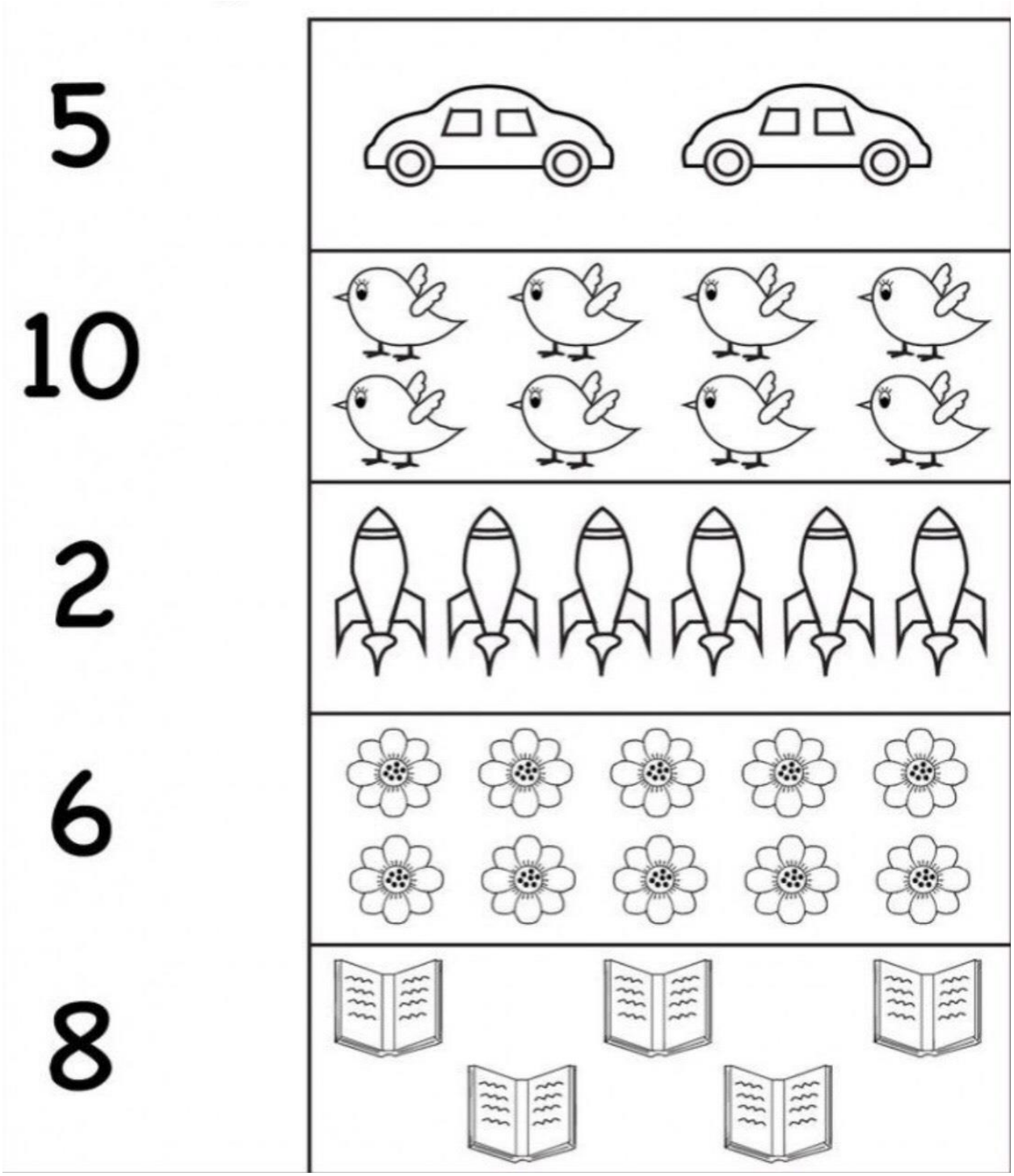

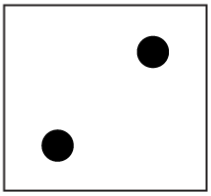

5

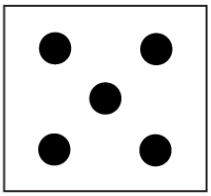

4

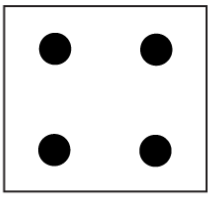

2

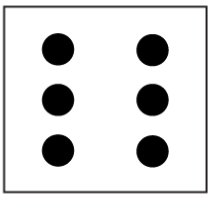

3

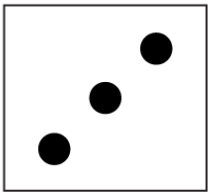

6

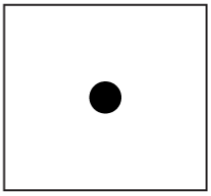

1

Bài 5:

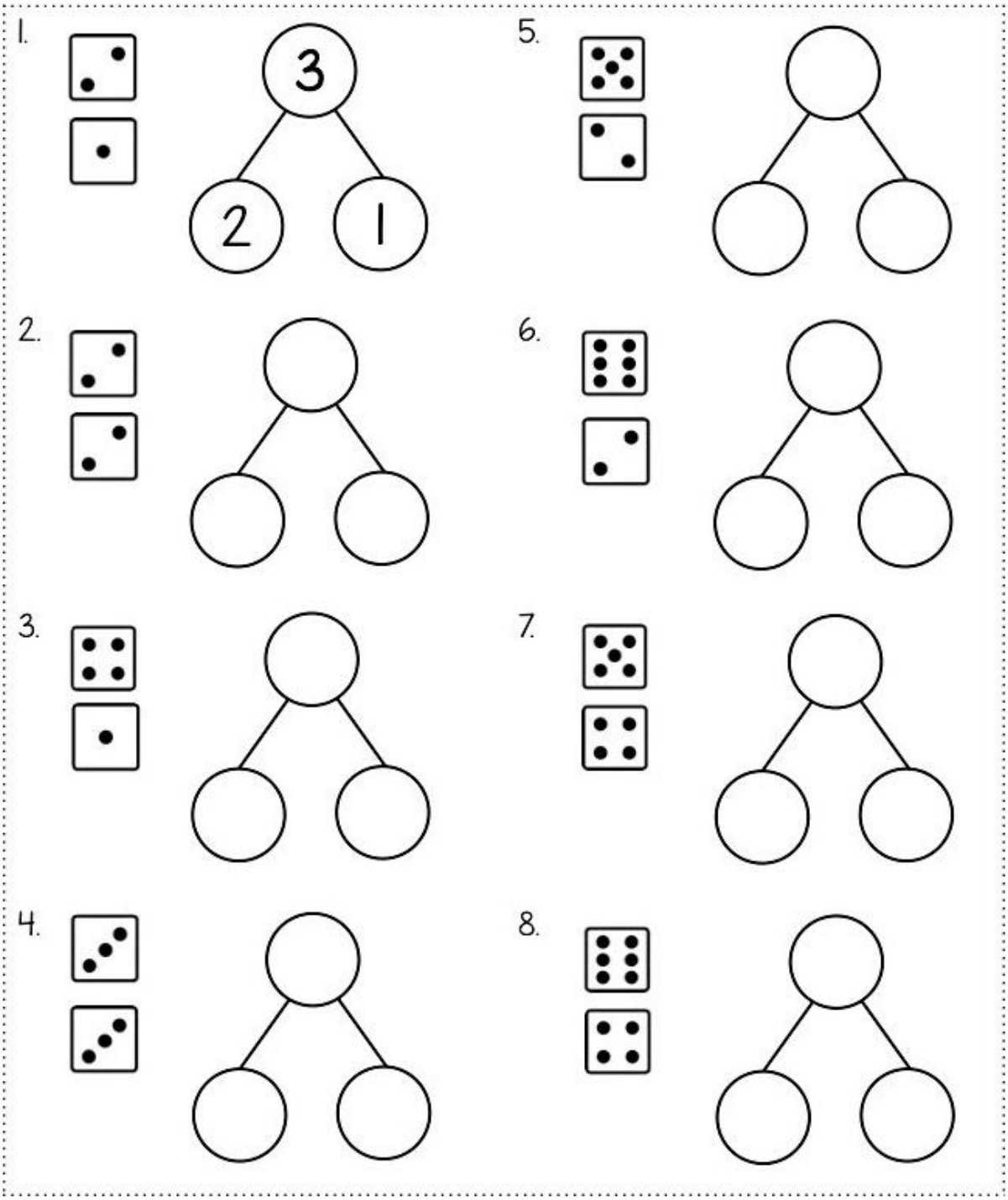

Bé hãy đếm số chấm tròn trong ô vuông và điền vào chỗ thích hợp

Bài 6:

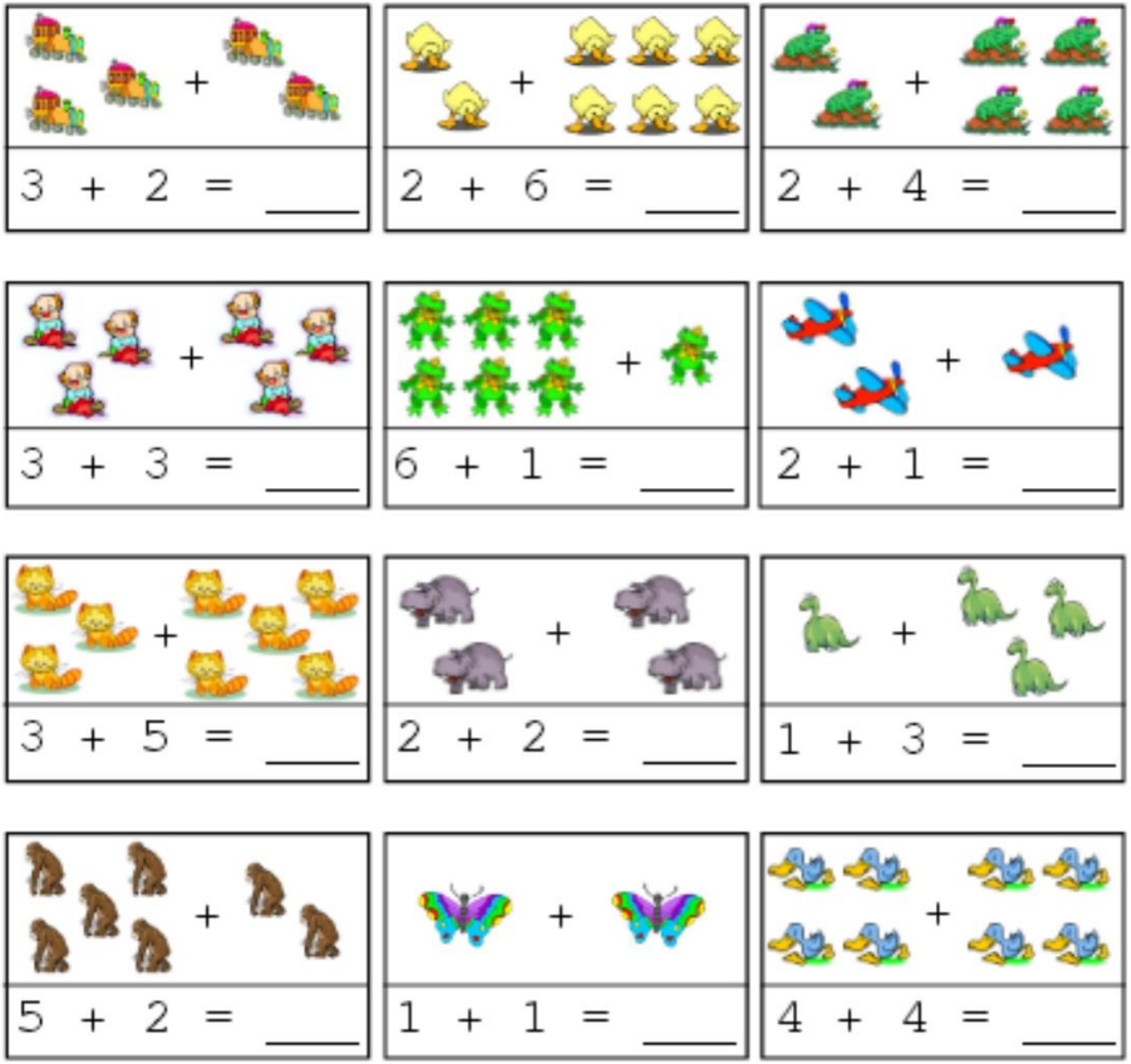

Hãy đếm và điền số thích hợp vào chỗ trống

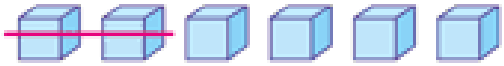	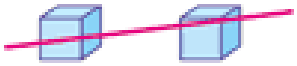
6 - 2 = ...	2 - 2 = ...
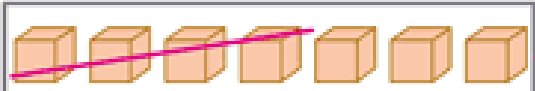	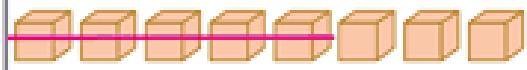
7 - 4 = ...	8 - 5 = ...
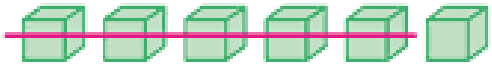	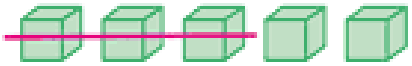
6 - 5 = ...	5 - 3 = ...
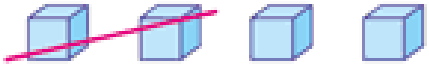	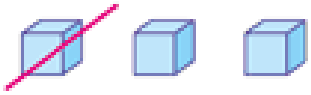
4 - 2 = ...	3 - 1 = ...
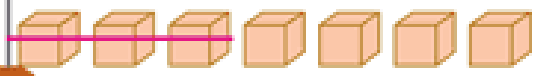	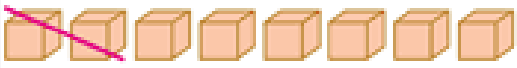
7 - 3 = ...	8 - 2 = ...

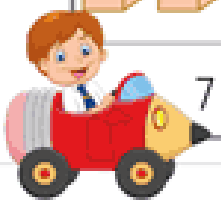

© www.mathskills4kids.com

Bài 7:

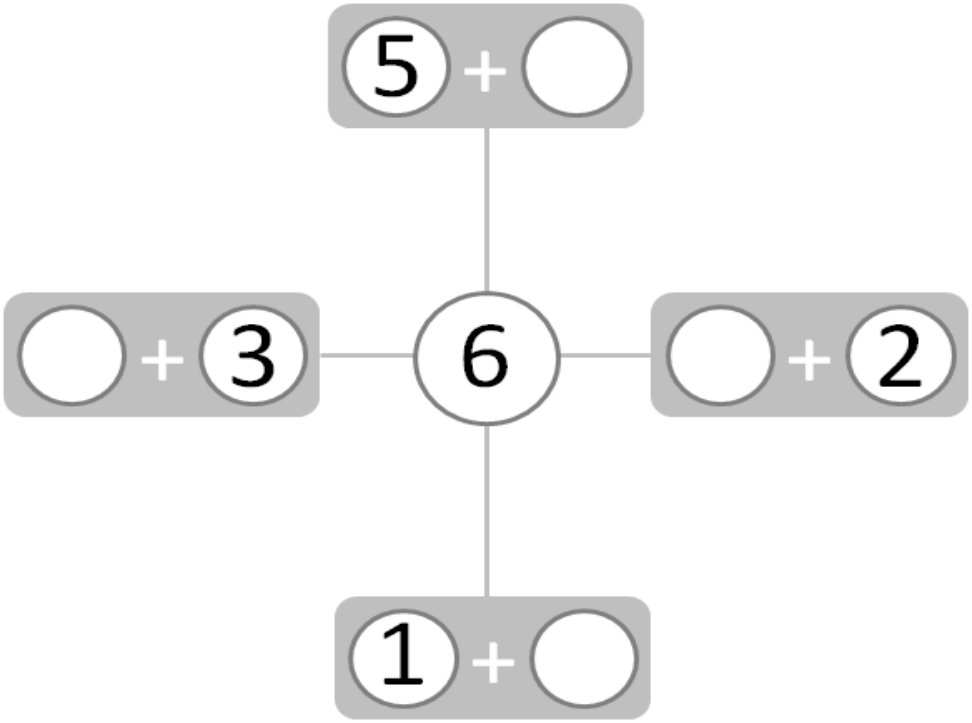

Tạo nhóm có số lượng là 9

Bài 8:

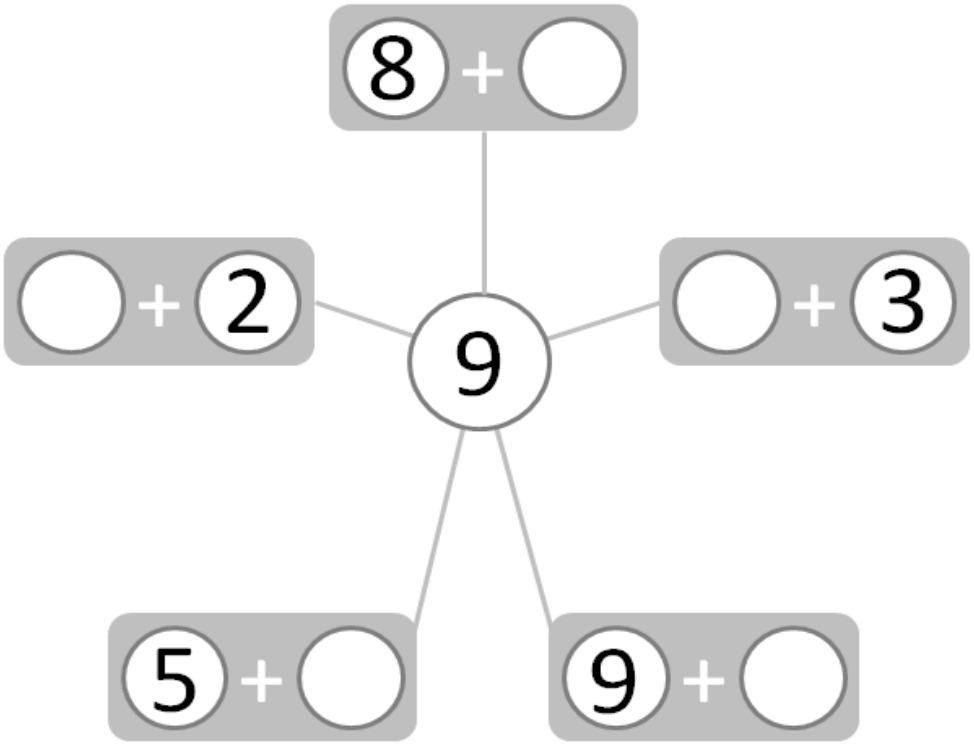

Tạo nhóm có số lượng là 9

Bài 9: Tô màu vàng vào ô có số 9

1	9	5	3	9	7	6
8	2	4	0	6	1	9
2	7	3	5	7	4	5
9	8	6	1	4	3	7
5	1	7	8	2	9	3

Bài 10:

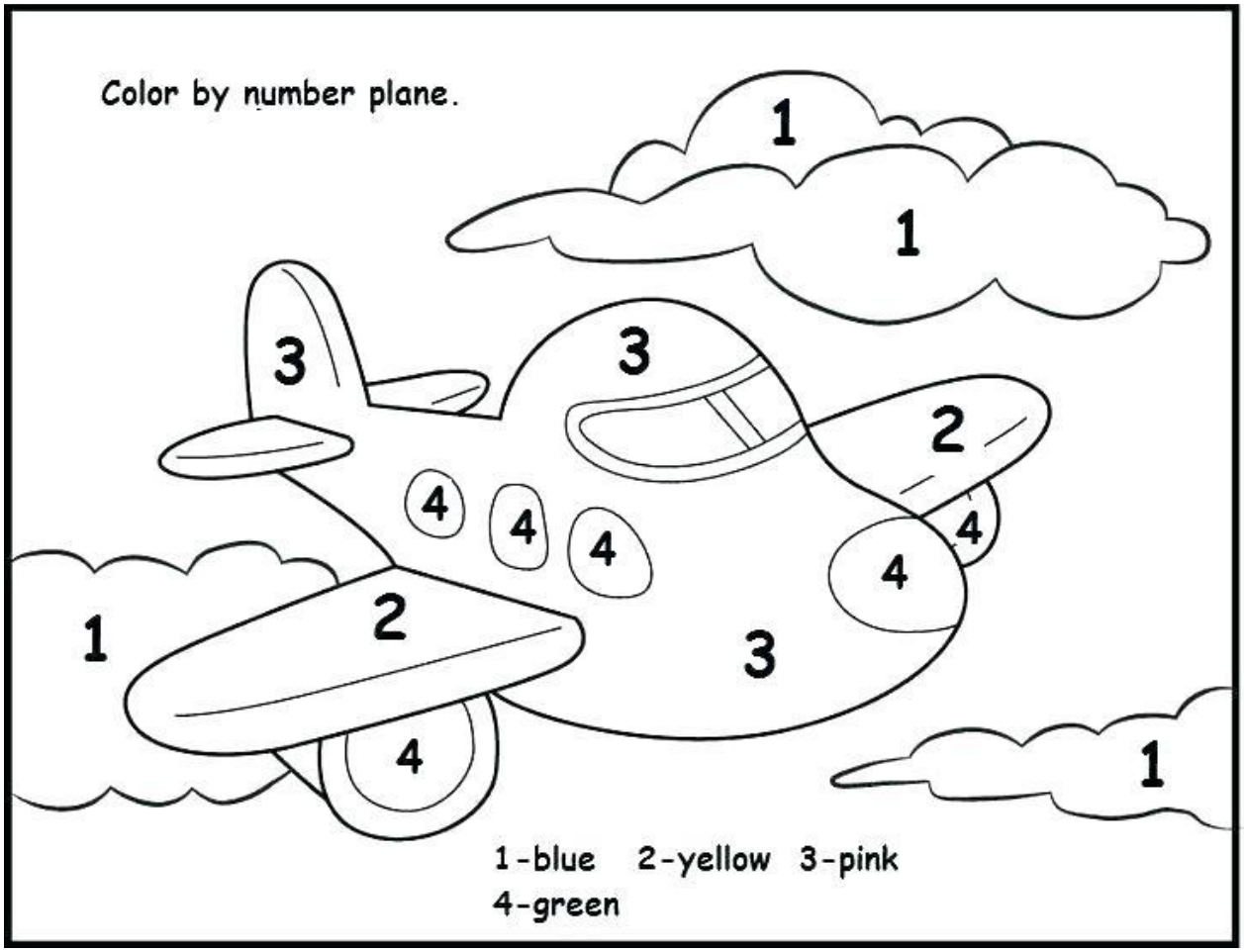

Bé hãy tô màu theo yêu cầu đề bài

1- Xanh nước biển 2- Màu vàng 3- Hồng 4- Xanh lá cây

Bài 11:

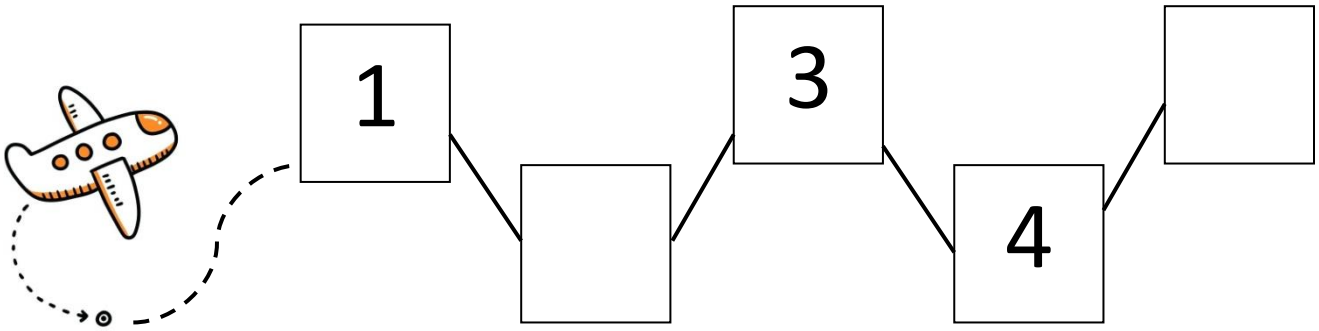

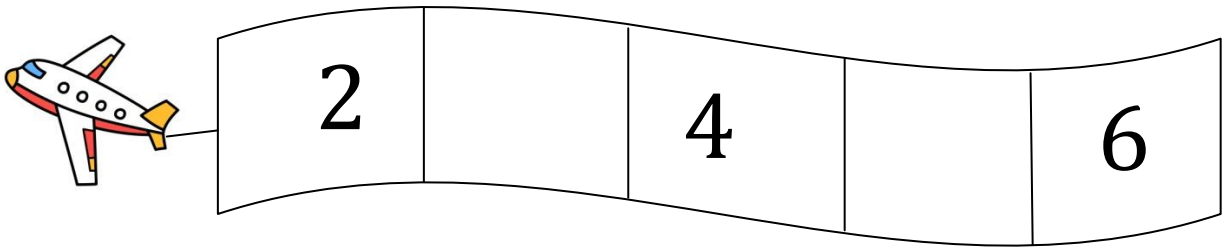

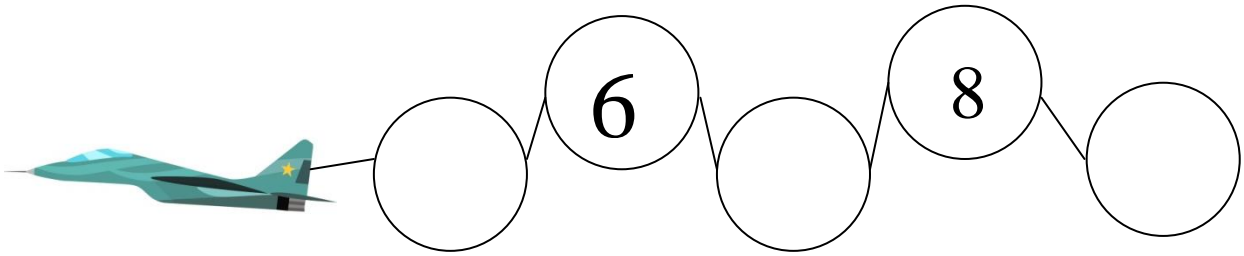

Bé hãy điền số theo thứ tự vào chỗ trống